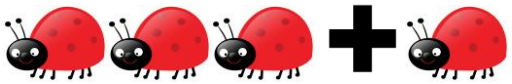

3 + 1 ____

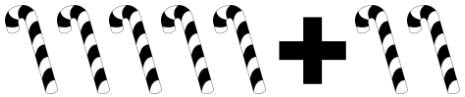

5 + 2 ____

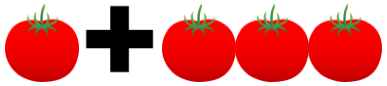

1 + 3 ____

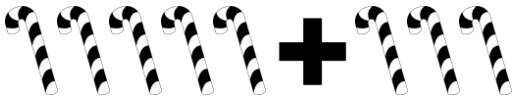

5 + 3 ____

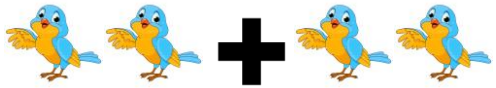

2 + 2 ____

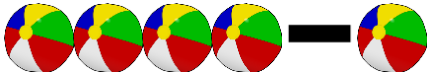

4 - 1 ____

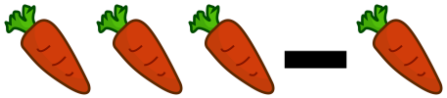

3 - 1 ____

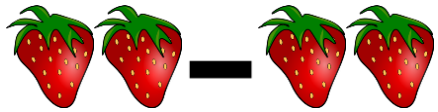

2 - 2 ____